Name:_____

Date Started:_____Date Completed:_____Score:_____

Learning Activity Sheet

Plant Parts and Their Functions

A. Match the part of the plant to its function. Write the letter of your answer in the blank.

_____1. 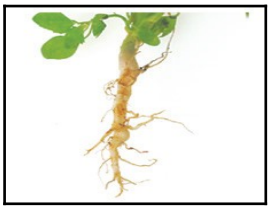

_____2. 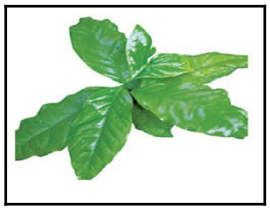

_____3. 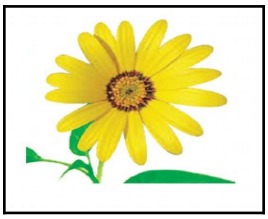

_____4. 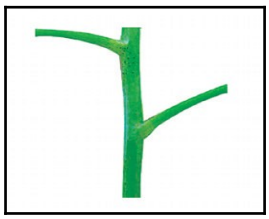

_____5. 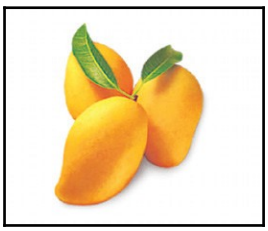

a. get water and nutrients from the soil

b. are used as food

c. make food for the plant

d. beautifies our home

e. carries water to the leaves

B. Draw a plant you know. Label its parts.