Name:_____

Date Started: _____Date Completed: _____Score:_____

Learning Activity Sheet
Solving Problems Involving
Parallel Lines Cut by a Transversal Line

Direction: Find the value of x, y, and z. Show your solutions. (2points each)

1.

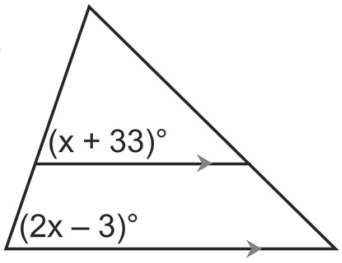

2.

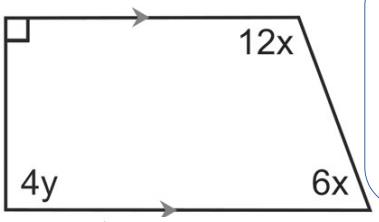

3.

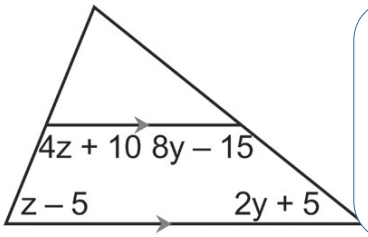

4.

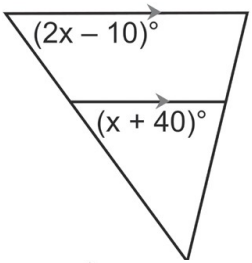

5.

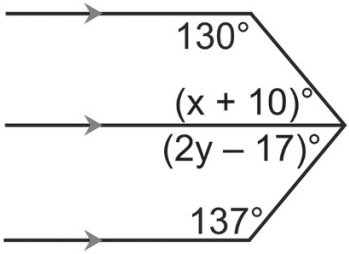